Finding the area of a rectangle using a rectangular grid

Grade 2 Geometry Worksheet

If each of the square is 1 cm (shown below), find the area for the shapes shown below.

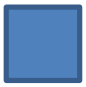 = 1 cm^2

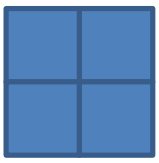	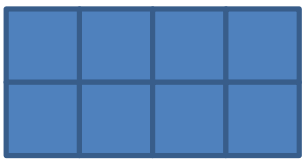
_____	_____
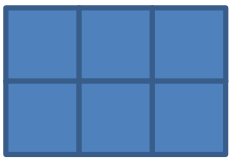	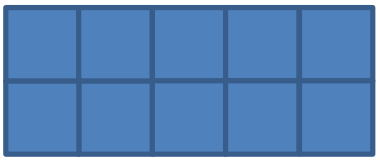
_____	_____
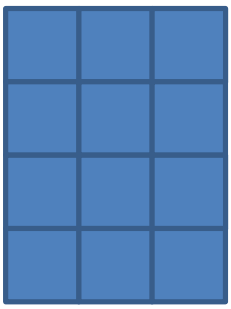	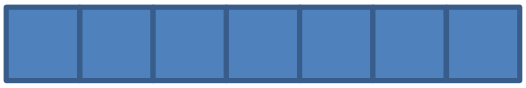
_____	_____
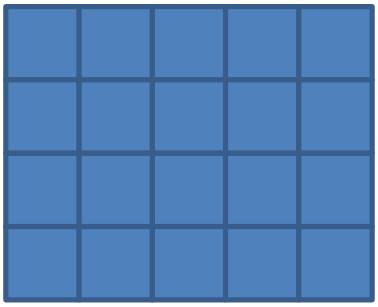	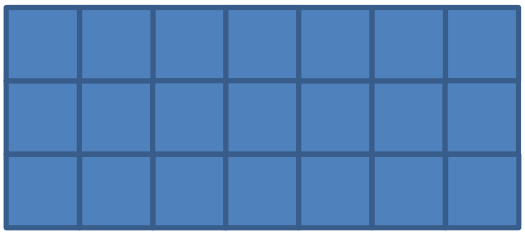
_____	_____